Indian School Nizwa

Subject : Mathematics

Worksheet – Ch:12 Handling data

Name : _____Date : _____Class : I Sec ___

I. From the given information , answer the following following questions :

FLOWERS NAME	NO OF FLOWERS
Roses	15
Lily	26
Sunflower	9
Lotus	15
Tulip	32

a) How many Lily flowers are there ?

_____

b) Which flower is less in number ?

_____

c) Name the flowers which are same in number ?

_____

d) Which flower is more in number ?

_____

e) Which is our National flower of India ?

_____

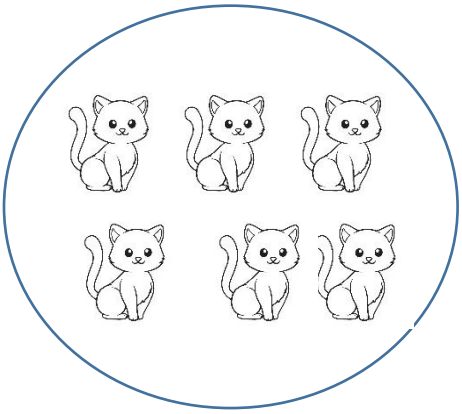

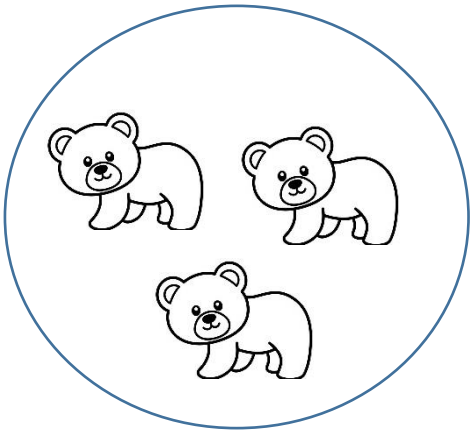

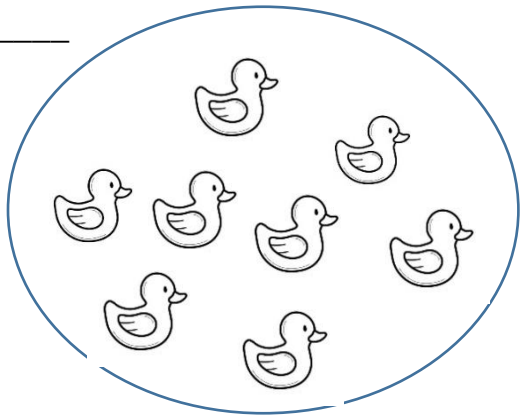

II Count and Color the pictures : Greater in number –Blue, Lesser in number - Green
.Find which picture is more in number : _____

_____ Kittens

_____ cubs

_____ducklings

III . Sneha had 3 green balloons , 5 red kites and , 2 stars

Joy had 3 bats , 2 balls and 3 cycle . Show by coloring the boxes .

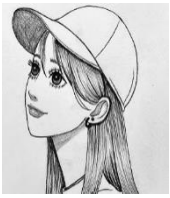

Sneha

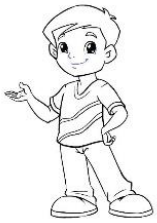

Joy

Who is having more things ? _____